Good Copy Snowflake

Words: _____

Gr. 3

Number of the Day:

Even or Odd?

Hundreds	Tens	ones

238

Build with Base 10 Blocks

Write the number in expanded form:

_____ + _____ + _____ =

10 more	
10 less	
100 more	
100 less	

Show with Coins

Name: Gr. 2

My Number

38

Draw it with Base Ten Blocks

Write It!

Tally It!

Before	My Number	After

© Jennifer Connett @ The Connett Connection 2017