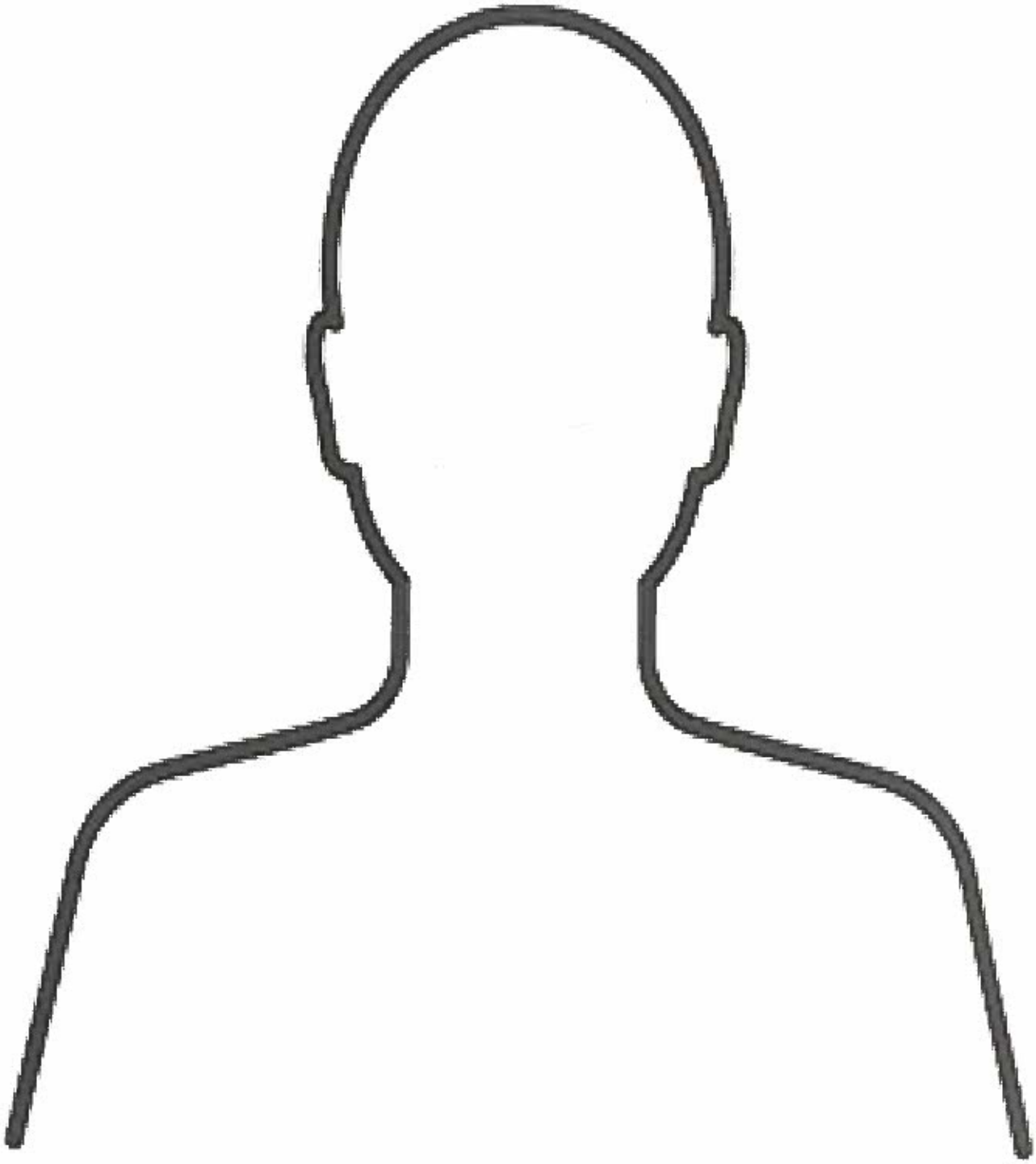

Read Stephanie's Ponytail by R. Munsch. Design and write about crazy hair.

Name Date

SPOT THE REGULAR SHAPES SHEET 3

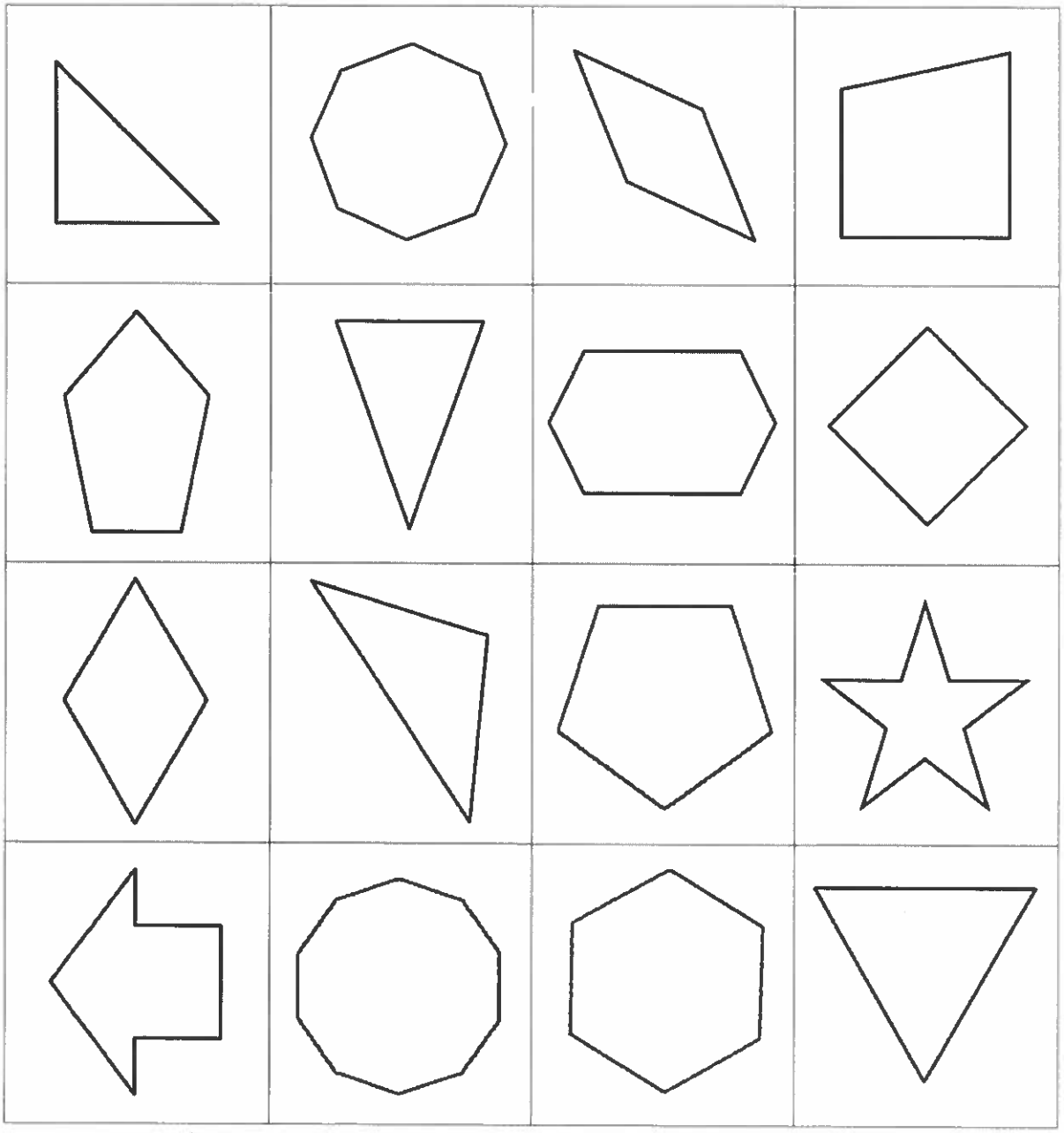

Shade the regular shapes.

How many of the regular shapes can you name?

Free Math Sheets, Math Games and Math Help
MATH-SALAMANDERS.COM

Name Date

SPOT THE REGULAR SHAPES SHEET 1

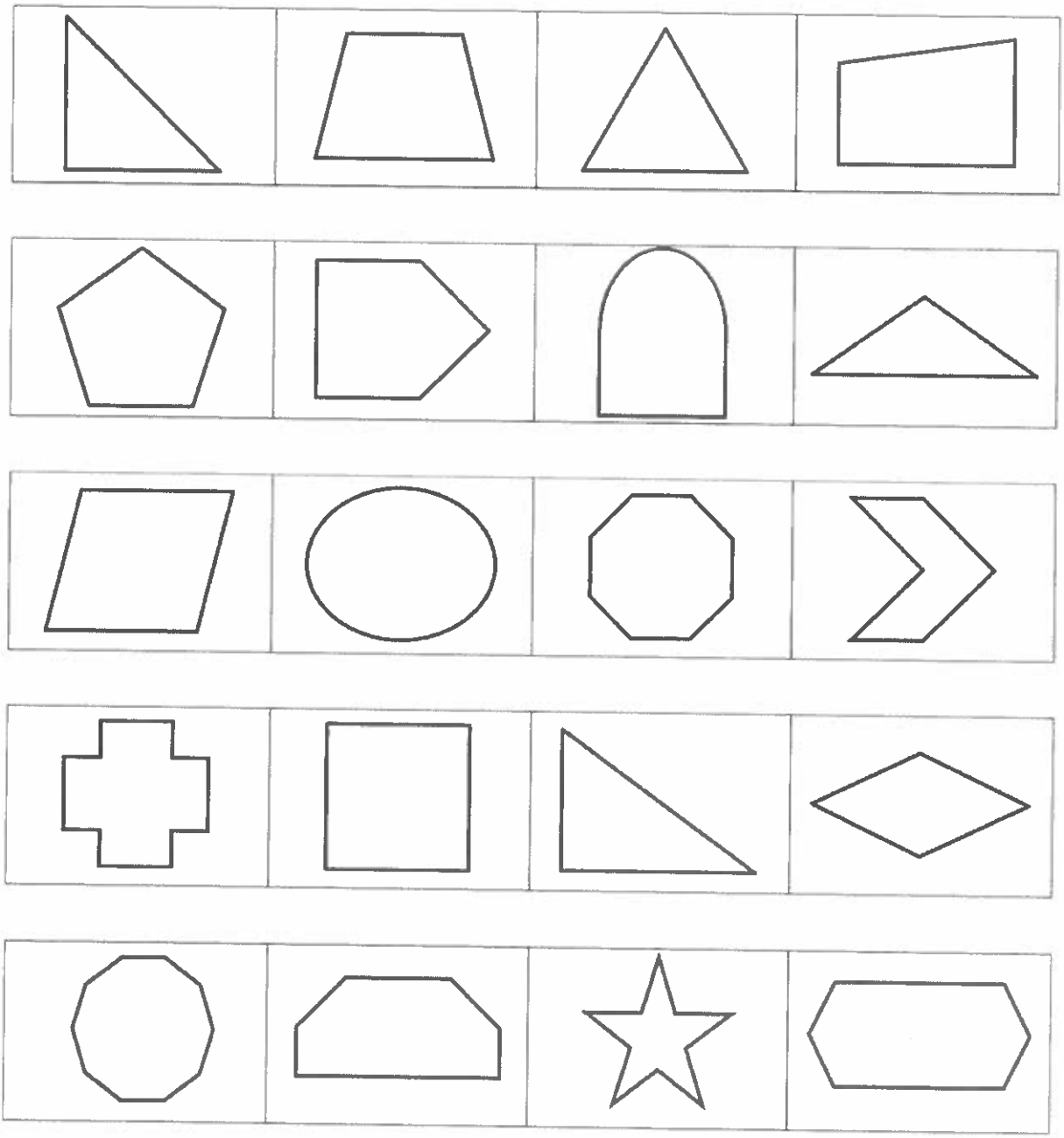

One of the shapes in each row is regular. Shade the regular shapes.

Free Math Sheets, Math Games and Math Help
MATH-SALAMANDERS.COM

Name: _____ Score: _____

Sides and Corners

Complete the table:

S.No	Shapes	Names	Number of sides	Number of angles
1	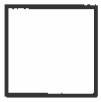			
2	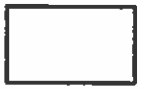			
3	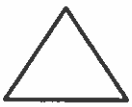			
4	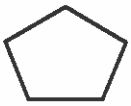			
5	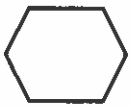			
6	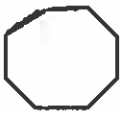			
7	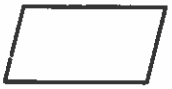			
8	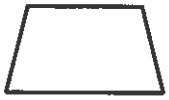			
9	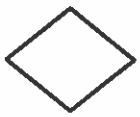			
10	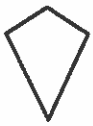			